Chapter Ten

MECHANICAL PROPERTIES OF FLUIDS

© NCERT not to be republished

MCQ I

10.1

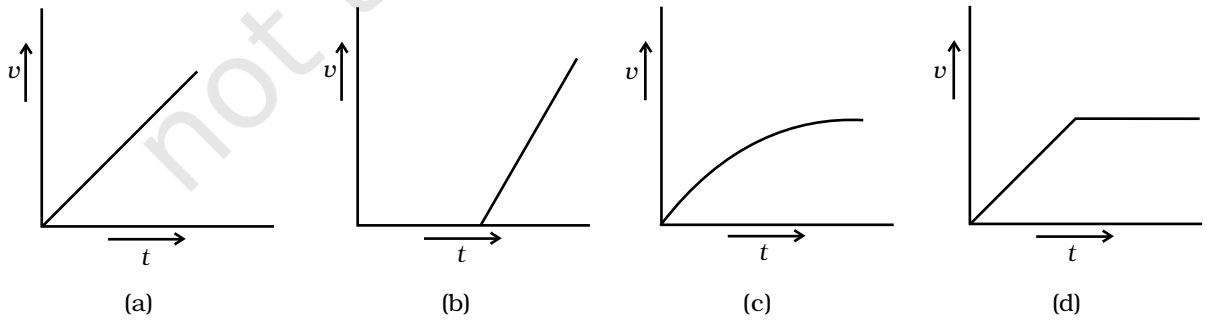

Fig. 10.1

A tall cylinder is filled with viscous oil. A round pebble is dropped from the top with zero initial velocity. From the plot shown in Fig. 10.1, indicate the one that represents the velocity (v) of the pebble as a function of time (t).

Get More Learning Materials Here : CLICK HERE www.studentbro.in

10.2

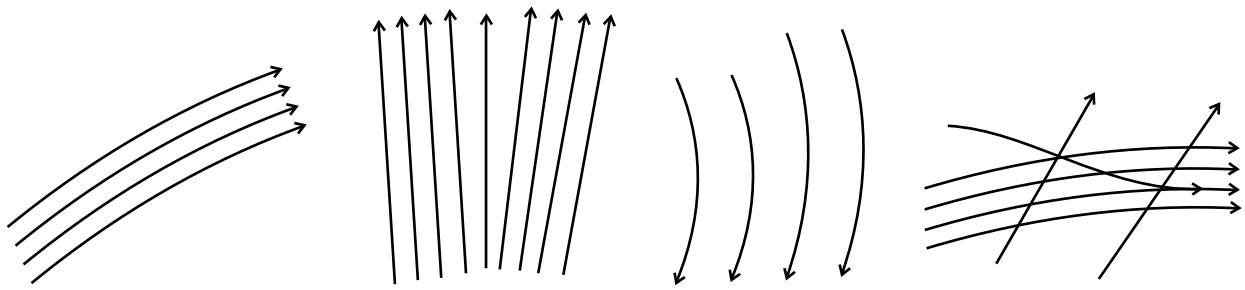

Fig. 10.2

Which of the following diagrams (Fig. 10.2) does not represent a streamline flow?

10.3 Along a streamline

(a) the velocity of a fluid particle remains constant.
(b) the velocity of all fluid particles crossing a given position is constant.
(c) the velocity of all fluid particles at a given instant is constant.
(d) the speed of a fluid particle remains constant.

10.4 An ideal fluid flows through a pipe of circular cross-section made of two sections with diameters 2.5 cm and 3.75 cm. The ratio of the velocities in the two pipes is

(a) 9:4
(b) 3:2
(c) $\sqrt{3} : \sqrt{2}$
(d) $\sqrt{2} : \sqrt{3}$

10.5 The angle of contact at the interface of water-glass is 0°, Ethylalcohol-glass is 0°, Mercury-glass is 140° and Methyliodide-glass is 30°. A glass capillary is put in a trough containing one of these four liquids. It is observed that the meniscus is convex. The liquid in the trough is

(a) water
(b) ethylalcohol
(c) mercury
(d) methyliodide.

MCQ II

10.6 For a surface molecule

(a) the net force on it is zero.
(b) there is a net downward force.

© NCERT not to be republished

Get More Learning Materials Here : CLICK HERE www.studentbro.in

(c) the potential energy is less than that of a molecule inside.
(d) the potential energy is more than that of a molecule inside.

10.7 Pressure is a scalar quantity because

(a) it is the ratio of force to area and both force and area are vectors.
(b) it is the ratio of the magnitude of the force to area.
(c) it is the ratio of the component of the force normal to the area.
(d) it does not depend on the size of the area chosen.

10.8

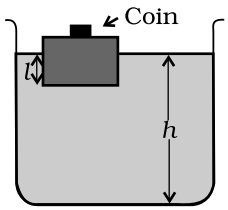

Fig. 10.3

A wooden block with a coin placed on its top, floats in water as shown in Fig. 10.3.

The distance l and h are shown in the figure. After some time the coin falls into the water. Then

(a) l decreases.
(b) h decreases.
(c) l increases.
(d) h increase.

10.9 With increase in temperature, the viscosity of

(a) gases decreases.
(b) liquids increases.
(c) gases increases.
(d) liquids decreases.

10.10 Streamline flow is more likely for liquids with

(a) high density.
(b) high viscosity.
(c) low density.
(d) low viscosity.

VSA

10.11 Is viscosity a vector?

10.12 Is surface tension a vector?

10.13 Iceberg floats in water with part of it submerged. What is the fraction of the volume of iceberg submerged if the density of ice is ρ_i = 0.917 g cm^{-3}?

10.14 A vessel filled with water is kept on a weighing pan and the scale adjusted to zero. A block of mass M and density ρ is suspended by a massless spring of spring constant k. This block is submerged inside into the water in the vessel. What is the reading of the scale?

© NCERT not to be republished

Get More Learning Materials Here : CLICK HERE www.studentbro.in

10.15 A cubical block of density ρ is floating on the surface of water. Out of its height L, fraction x is submerged in water. The vessel is in an elevator accelerating upward with acceleration a. What is the fraction immersed?

SA

10.16 The sap in trees, which consists mainly of water in summer, rises in a system of capillaries of radius $r = 2.5\times10^{-5}$ m. The surface tension of sap is $T = 7.28\times10^{-2}$ Nm^{-1} and the angle of contact is 0°. Does surface tension alone account for the supply of water to the top of all trees?

10.17 The free surface of oil in a tanker, at rest, is horizontal. If the tanker starts accelerating the free surface will be titled by an angle θ. If the acceleration is a m s^{-2}, what will be the slope of the free surface?.

10.18 Two mercury droplets of radii 0.1 cm. and 0.2 cm. collapse into one single drop. What amount of energy is released? The surface tension of mercury $T = 435.5 \times 10^{-3}$ N m^{-1}.

10.19 If a drop of liquid breaks into smaller droplets, it results in lowering of temperature of the droplets. Let a drop of radius R, break into N small droplets each of radius r. Estimate the drop in temperature.

10.20 The sufrace tension and vapour pressure of water at 20°C is 7.28×10^{-2} Nm^{-1} and 2.33×10^{3} Pa, respectively. What is the radius of the smallest spherical water droplet which can form without evaporating at 20°C?

LA

10.21 (a) Pressure decreases as one ascends the atmosphere. If the density of air is ρ, what is the change in pressure dp over a differential height dh?

(b) Considering the pressure p to be proportional to the density, find the pressure p at a height h if the pressure on the surface of the earth is p_0.

(c) If $p_0 = 1.03\times10^{5}$ N m^{-2}, $\rho_0 = 1.29$ kg m^{-3} and $g = 9.8$ m s^{-2}, at what height will the pressure drop to (1/10) the value at the surface of the earth?

(d) This model of the atmosphere works for relatively small distances. Identify the underlying assumption that limits the model.

10.22 Surface tension is exhibited by liquids due to force of attraction between molecules of the liquid. The surface tension decreases

© NCERT not to be republished

Get More Learning Materials Here : CLICK HERE www.studentbro.in

with increase in temperature and vanishes at boiling point. Given that the latent heat of vaporisation for water L_v = 540 k cal kg^{-1}, the mechanical equivalent of heat J = 4.2 J cal^{-1}, density of water $\rho_w = 10^3$ kg l^{-1}, Avagadro's No $N_A = 6.0 \times 10^{26}$ k mole $^{-1}$ and the molecular weight of water M_A = 18 kg for 1 k mole.

(a) estimate the energy required for one molecule of water to evaporate.

(b) show that the inter–molecular distance for water is

$$d = \left[\frac{M_A}{N_A} \times \frac{1}{\rho_w}\right]^{1/3}$$ and find its value.

(c) 1 g of water in the vapor state at 1 atm occupies 1601cm^3. Estimate the intermolecular distance at boiling point, in the vapour state.

(d) During vaporisation a molecule overcomes a force F, assumed constant, to go from an inter-molecular distance d to d'. Estimate the value of F.

(e) Calculate F/d, which is a measure of the surface tension.

10.23 A hot air balloon is a sphere of radius 8 m. The air inside is at a temperature of 60°C. How large a mass can the balloon lift when the outside temperature is 20°C? (Assume air is an ideal gas, R = 8.314 J mole^{-1}K^{-1}, 1 atm. = 1.013×10^5 Pa; the membrane tension is 5 N m^{-1}.)

© NCERT not to be republished

Get More Learning Materials Here : CLICK HERE www.studentbro.in